Missing Items

Something is missing from the addition. The TOTAL is not missing. The total is 5. How many are in the second group? That is what is missing! There should be a total of 5 dots. Draw 4 in the face of the second dice.	**5** • + ☐ 1 + _____
There should be a total of 4 dots. The face of the second dice has two. There are none on the face of the first dice, so you need to draw them. Read: "2 plus what number makes 4?" or, "2 and how many more makes 4?" or, "What number and 2 makes 4?"	**4** ☐ + ⚁ _____ + 2

1. Complete the addition. Draw the missing dots. The total is on top.

3 • + ☐ **a.** 1 + _____	**3** ⚁ + ☐ **b.** 2 + _____	**5** ☐ + ⚃ **c.** _____ + 4
5 ⚁ + ☐ **d.** 3 + _____	**5** ☐ + ⚁ **e.** _____ + 2	**4** ☐ + ⚁ **f.** _____ + 3
5 ⚃ + ☐ **g.** 5 + _____	**4** ☐ + • **h.** _____ + 1	**4** ☐ + ⚁ **i.** _____ + 2

© Taina Maria Miller