Pounds, Part 2

One pound. 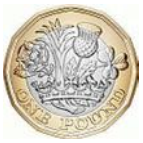 £1 or £1.00	Two pounds. 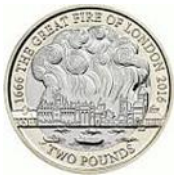 £2 or £2.00	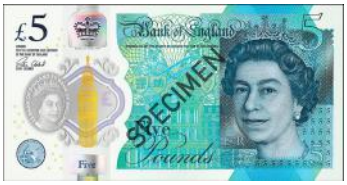 Five pounds: £5 or £ 5.00.	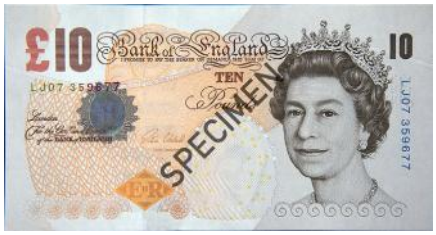 Ten pounds: £10 or £10.00.
Write the "£" symbol in front of pound amounts. First write the pounds, then a decimal point, and then the pence.		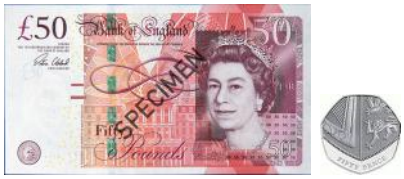 £50.50	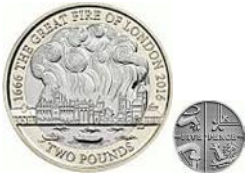 £2.05

1. How much money is there? Write the amount in pounds.

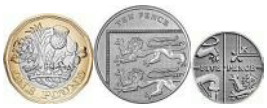 **a.** £_____	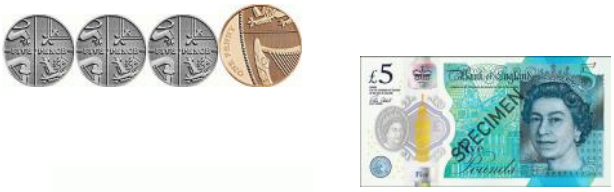 **b.** £_____
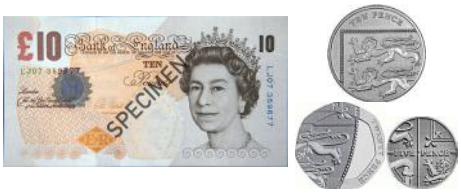 **c.** £_____	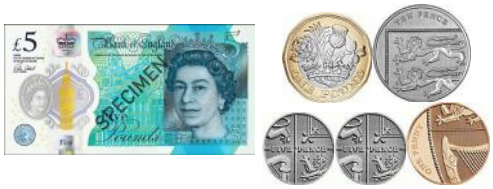 **d.** £_____
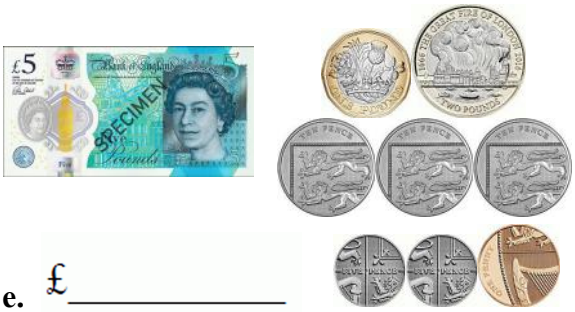 **e.** £_____	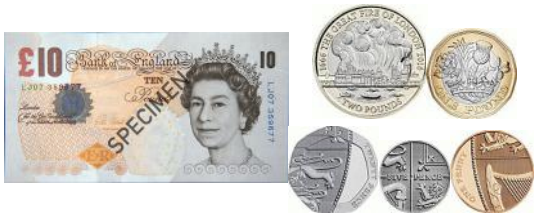 **f.** £_____