Fact Families - 13 and 14

1. Fill in. In each fact family, color the marbles so they match the numbers in it.

Fact families with 13		
10, 3, and 13	10 + 3 = _____	13 – 10 = _____
	3 + 10 = _____	13 – 3 = _____
9, _____, and 13	9 + _____= 13	_____– _____= _____
	_____+ _____= _____	_____– _____= _____
8, _____, and 13	8 + _____= 13	_____– _____= _____
	_____+ _____= _____	_____– _____= _____
7, _____, and 13	7 + _____= 13	_____– _____= _____
	_____+ _____= _____	_____– _____= _____

2. Connect with a line the problems that are from same fact family. You don't need to write the answers.

13 – 7 = ■		11 – 4 = ■		12 – 7 = ■
5 + ■ = 12		11 – 8 = ■		13 – 6 = ■
11 – 3 = ■		5 + ■ = 13		3 + ■ = 12
8 + ■ = 13		12 – 5 = ■		13 – 5 = ■
12 – 3 = ■		6 + ■ = 13		3 + ■ = 11
■		9 + ■ = 12		4 + ■ = 11